Prénom :

Date :

Premières écritures additives

Calcul

1. Ecris *l'écriture mathématique :*

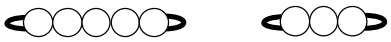

5 + 3 = ...

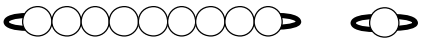

9 + 1 = ...

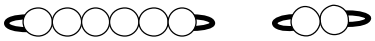

..... + ... = ...

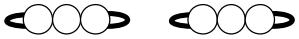

..... + ... = ...

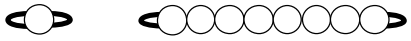

..... + ... = ...

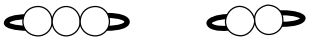

..... + ... = ...

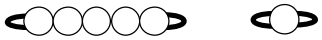

..... + ... = ...

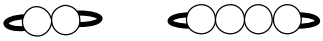

..... + ... = ...

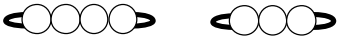

..... + ... = ...

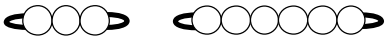

..... + ... = ...

2. Ecris *l'écriture mathématique :*

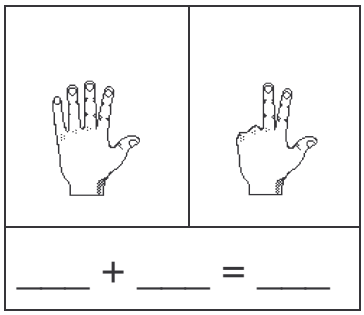

____ + ____ = ____

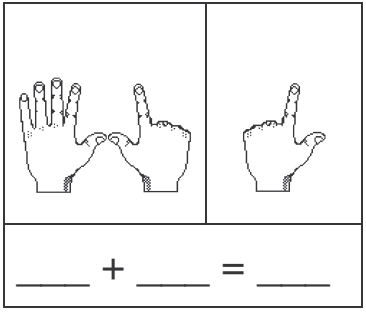

____ + ____ = ____

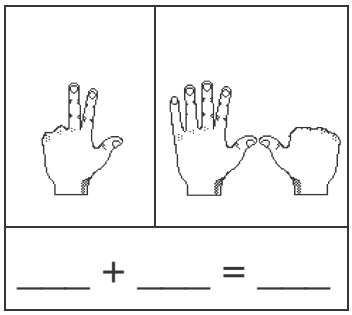

____ + ____ = ____